Name: Mathematics Homework 1

If you have access to the Internet, you can use www.achildsguideto.com to help you to get your homework correct.

See if you can answer the following questions:

1.

Smallest Largest

12.4 0.0124 1.24000

12.04 124

2.

Partition 23.3

3.

Partition 18.67

4.

Partition 201.079

5.

Calculate: 2.4 + 5.4

Show your working and put your answer in the box on the right.

6.

Calculate: 8.4 + 3.7

Show your working and put your answer in the box on the right.

7.

Calculate: 84 + 3.7 + 9.04

Show your working and put your answer in the box on the right.

8.

Calculate: 102.4 + 31 + 9.97

Show your working and put your answer in the box on the right.

9.

Calculate: 12.5 + 6 + 10.07 + 9.382

Show your working and put your answer in the box on the right.

10.

Draw a line pairing up the numbers that add up to make 1.

0.19	0.91
0.54	0.79
0.07	0.46
0.21	0.3
	0.56
	0.81